Y.M **Summative- Assessment-I** **Time: 2.45m**

Class: 1st **Sub: English** **Marks: 80**

I. Answer any 5 questions. **5x6=30m**

1. What trick did the stork play?
2. How many persons and animals were there altogether?
3. What should we eat more?
4. In whose garden was the carrot grown?
5. What did the fox prepare?
6. Which type of family do you have?

II. Fill in the blanks.with suitable vowels to name the pictures. 5x1=5m

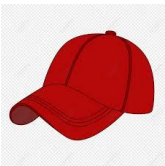
C ___ p

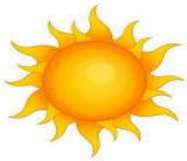
s ___ n

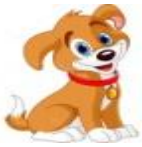
___ o g

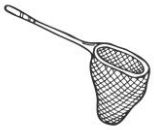
n___ t

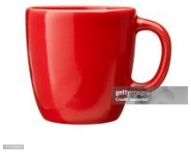
c ___ p

III. Tick (√) the correct option. **5x2=10m**

1. What did the fox prepare?

a) soup ☐ b) Burger ☐ c) Both ☐

2. What is the age of Aayush?

a) Six years ☐ b) five years ☐ c) four years ☐

3. Where do we learn to read and write?

a) School ☐ b) Temple ☐ c) Bank ☐

4. Who belled the cat?

a) A wise mouse ☐ b) The grocer ☐ c) No one ☐

5. Who invited the stork for dinner?

a) The fox ☐ b) The lion ☐ c) The snake ☐

IV. Write is 'or' are and has/have in the blank space. **5x2=10m**

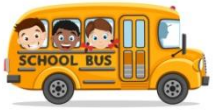

A bus _____ four wheels.

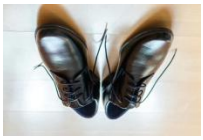

This _____ a pair of shoes.

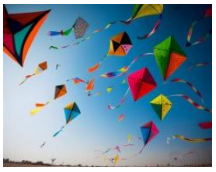

we _____ kites.

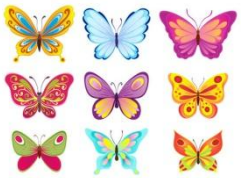

These _____ butterflies.

V. Match the opposite. **5x2=10m**

1. Hard a) short
2. deep b) broad
3. long c) soft
4. narrow d) sour
5. sweet e) shallow

VI. Change one letter write the new words formed. **5x2=10m**

1. Eat _____ _____
2. Top _____ _____
3. play _____ _____
4. make _____ _____
5. Heat ____ _____

VII.

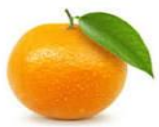

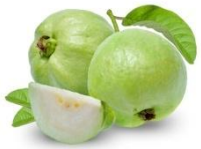

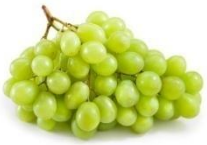

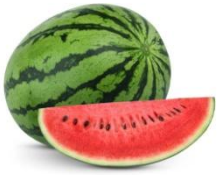

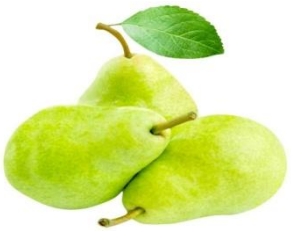

Look at the picture and Rearrange the letters. **5x1=5m**

RANOEG UAAGV RGEASP AWTREMEONL EAPR

Y.M **Summative- Assessment-I** **Time: 2.45m**

Class: 1st **Sub: Maths** **Marks: 80**

I. Write M for more L for less. **5x2=10m**

1. 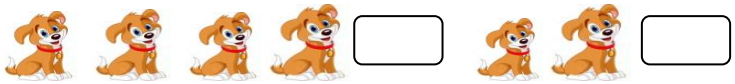

2. 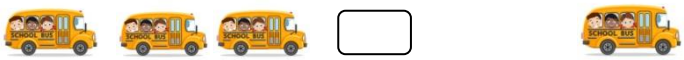

3. 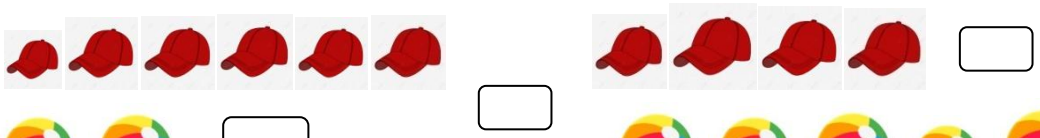

4. 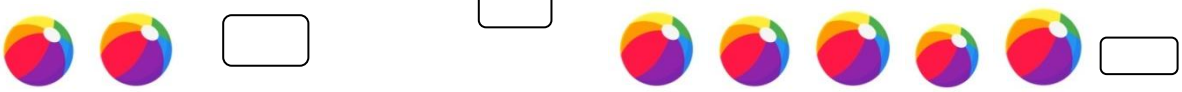

5. 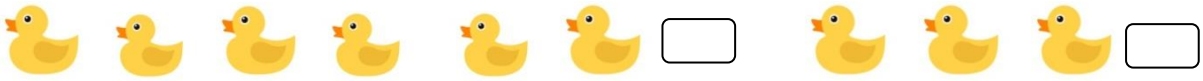

II. Circle the smallest numbers. Tick(√) biggest number. **5x2=10m**

1. 20 15 14

2. 17 19 16

3. 16 11 15

4. 0 9 6

5. 10 18 13

III.

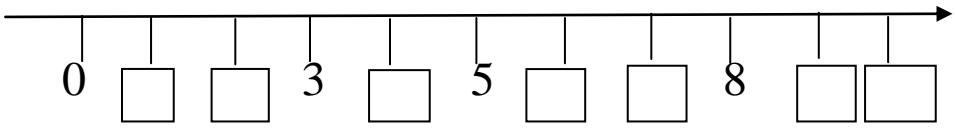

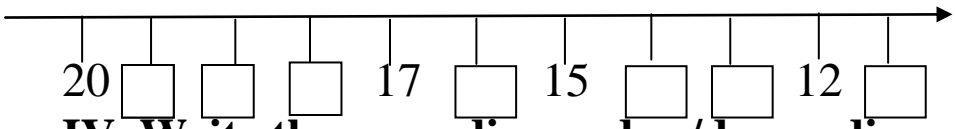

Complete the number line. **2x2$^{1/2}$=5m**

IV. Write the ascending order /descending order. **5x3=15m**

1. 70, 69, 72,7,15,68
2. 6,12, 17,19,2
3. 11, 12, 16, 15,19,20
4. 44,68,94,23
5. 35,50,12,49

V. Match the following. **5x2=10m**

54	nine	89
72	Thirty five	9
35	Eight nine	
	Fifty four	
	Seventy two	

VI. Write numbers come, before /between /after the given numbers.
10x1=10m

1. 8 ___10 2) ____ 72 3) ___ 44 ____ 4) 10 ___ 12
5) 69 ____ 6) ___ 12 ___ 7) 58 ___ 60 8) 81 ____
9) ___ , ___ 62 10) 19 _____

VII. Write the number names. **5x2=10m**

1. 68 = _____
2. 91 =_____
3. 25 = _____
4. 90 = _____
5. 39 = _____

VIII.

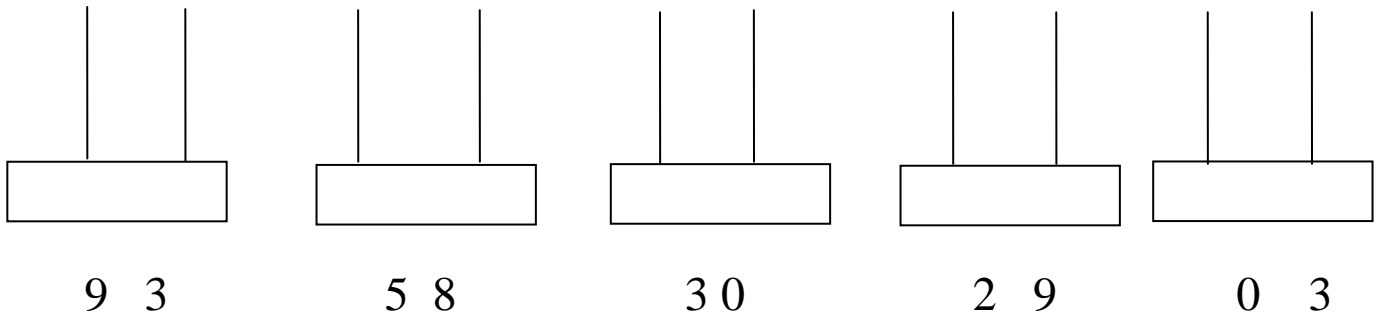

Draw the correct number of beads. **5x2=10m**

Y.M **Summative- Assessment-I** **Time: 2.45m**

Class: 1st **Sub: EVS** **Marks: 80**

I. Answer any 5 questions. **5x6=30m**

1. Write all the parts of a plant.
2. Which animals are called birds?
3. Why do wear clothes?
4. Write the food items you eat in your lunch.
5. What do you mean by domestic animals?
6. What is bamboo?

II. Fill in the blanks. **5x2=10m**

1. Plants are found in different _____ and sizes.
2. We must _____ our food nicely.
3. Our five organs are like our best_____.
4. Shrubs have _____ and hard stems.
5. Rabbit and fish are _____ animals.

III. **Tick (√) the correct answer.** **5x2=10m**

1. Which of the following is a shrub?

a) Neem ☐ b) Banyan ☐ c) trees ☐ d) branches ☐

2. A _____ lives in a forest.

a) housefly ☐ b) goat ☐ c) dog ☐ d) lion ☐

3. We have _____ ears.

a) One ☐ b) two ☐ c) three ☐ d) four ☐

4. We must not _____ plants.

a) Grow ☐ b) cut ☐ c) water ☐ d) none of these ☐

5. We go to school in our _____.

a) Dull dress ☐ b) fancy dress ☐ c) uniform ☐ d) night dress ☐

IV. Write 'T' for true 'F' for false. **5x1=5m**

1. We have two ankles. ☐
2. We smell with our eyes. ☐
3. Pucca houses are mostly found in villages. ☐
4. We get oxygen from plants. ☐
5. Coconut is also a shrub. ☐

V.

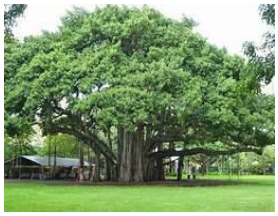

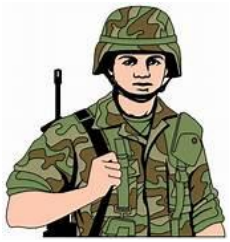

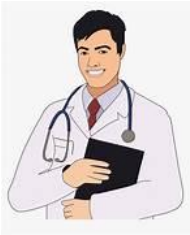

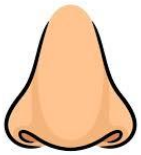

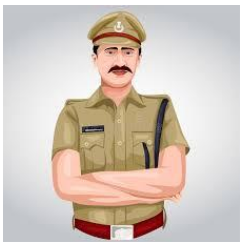

Look at the picture and write their names. 5x2=10m

VI. Match the following. 5x1=5m

1.

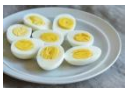

Rice

2.

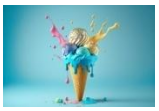

Pomegranate

3.

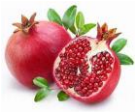

Cauliflower

4.

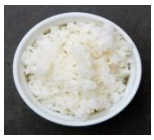

Ice cream

5.

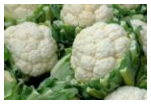

eggs

VII.

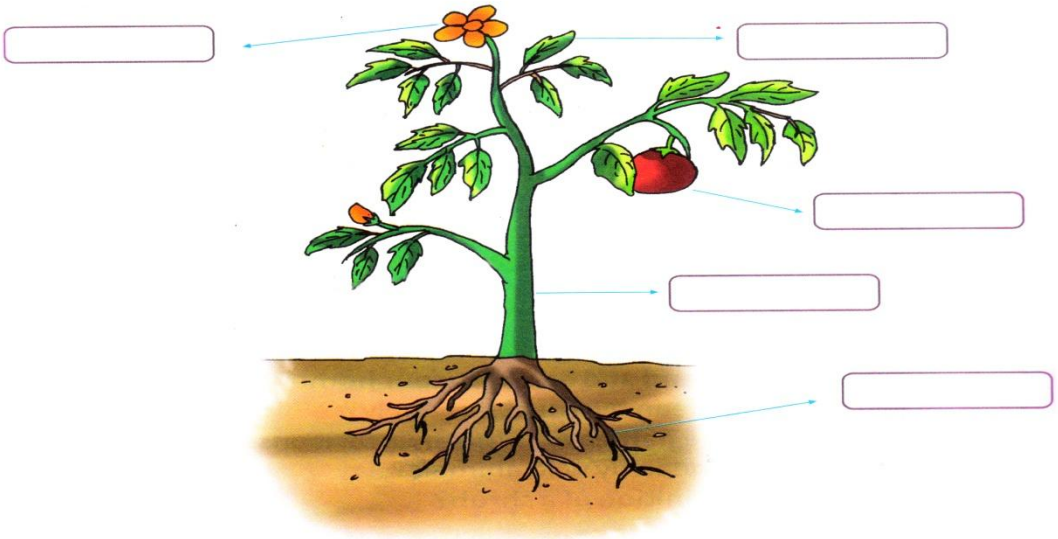

Lable the part of a plant. 5x2=10m

Y.M **Summative- Assessment-I** **Time: 2.45m**

Class: 2nd **Sub: English** **Marks: 80**

I. Answer any 5 questions. **5x6=30m**

1. When was the moon shaped like a bow?
2. Who was mischievous?
3. Which axe did the Goddess bring first?
4. Whom is he speaking to?
5. Who played the flute?
6. What should we say if we meet a cat?

II. Fill in the blanks. **5x2=10m**

1. He got the _____ of his honesty.
2. Now it is round as an _____.
3. The ant fell into the _____.
4. A wolf stole a _____ from a flock of sheep.
5. The monkey _____ and fell on the ground.

III. Tick (√) the correct option. **5x1=5m**

1. Who looks up?

a) Mother ☐ b) child ☐ c) Both ☐

2. Who was wet all over?

a) Monkey ☐ b) Elephant ☐ c) Both ☐

3. What of these was his axe?

a) Gold ☐ b) silver ☐ c) Iron ☐

4. What is shining?

a) Moon ☐ b) sun ☐ c) stars ☐

5. Who feel in the river?

a) Ant ☐ b) Dove ☐ c) both ☐

IV.

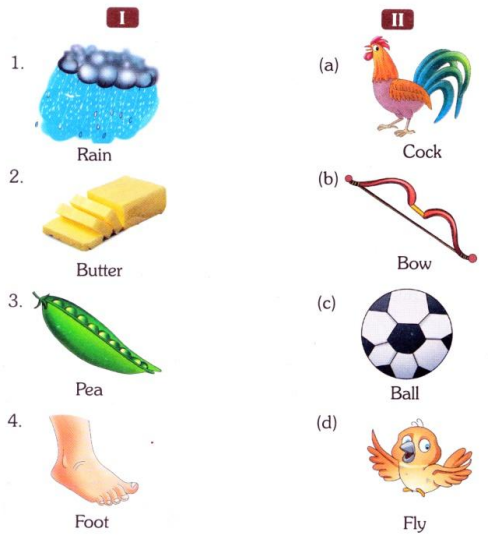

Match the following. **4x2=8m**

V. Look at the picture and write name these people. 5x2=10m

1. 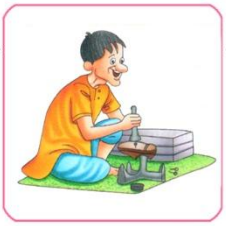

One who mends our shoes is called

_____

2. 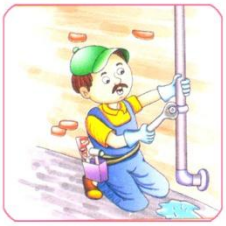

One who repairs our taps is called

_____

3. 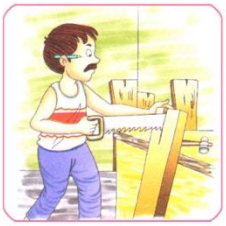

One who makes furniture is called

_____

4. 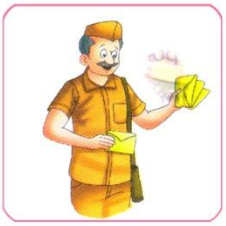

One who brings letters for us is called

_____

5. 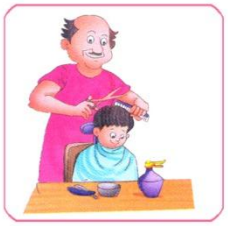

One who cuts hair is called

_____

VI. Write the two sentences in to single sentence. 3x2=6m

1. Rahul saw the sun. The sun was shining in the sky.
2. Arjun saw karan. Karan was shooting a bird.
3. I watched the boys. The boys were fighting with each other.

VII. Complete the following table. 3x2=6m

	er	est
Close		
Thin		
Hot		

VIII. Write the past tense of the following words. 5x1=5m

1. Go _____
2. Say _____
3. Meet _____
4. Invite _____
5. Run _____

Y.M **Summative- Assessment-I** **Time: 2.45m**

Class: 2nd **Sub: Maths** **Marks: 80**

I. Word problems. **3x5=15m**

1. There are 8 parrots,6 hens and 9 pigeons in the park. How many birds are there in the park?

2. There are 5 bicycles on the road. Each bicycle has 2 wheels. How many wheels are there altogether?

3. Rakesh's mother made 18 jalebis. She gave 2 jalebis to each friend Of her son Rakesh. How many friends got the jalebis at Rakesh's house?

II. Show the division fact on the number line. **5x2=10m**

1. 18÷ 3=6

2. 21÷ 7=3

3. 19-4

4. 2+4

5. 5x2

III. Write the following Increasing/Decreasing order. **5x2=10m**

1. 996, 230, 755, 329,828

2. 220,105,962,888,610

3. 15,50,90,150,75, 25

4. 758,225,428,961,575

5. 7, 45,55,175,15,10

IV.

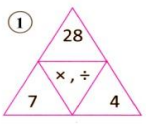

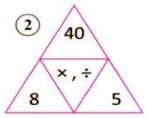

Read the following multiplication and division facts. **2x5=10m**

V. Tick (√) the correct option. **5x1=5m**

1. Out of 50 students,12 are absent. How many are present.

a) 62 ☐ b)48 ☐ c) 38 ☐

2. The number 'one hundred' has _____ digits in all.

a)4 ☐ b) 2 ☐ c) 3 ☐

3 '____'is the sign for:

a) Subtraction ☐ b) addition ☐ c) both

4. The sign of division is :

a) - ☐ b) + ☐ c) x ☐ d)÷ ☐

5. The short form of '240+3' is :

a) 242 ☐ b) 253 ☐ c) 243 ☐

5x2=10m

VI. Write the place value and face value of the digit underlined.

	Place value	Face value	**5x2=10m**
1. 1 9 1	_____	_____	
2. 1 0 8	_____	_____	
3. 4 8 9	_____	_____	
4. 9 4 6	_____	_____	
5. 6 5 4	_____	_____	

VII. Write the numbers and number names. **5x2=10m**

1. 4 tens and 7 ones ☐ _____
2. 8 tens and 3 ones ☐ _____
3. 2 tens and 3 ones ☐ _____
4. 1 tens and 4 ones ☐ _____
5. 6 ones and 2 tens ☐ _____

VIII. Write the tables of 2 & 6. **5x2=10m**

Y.M **Summative- Assessment-I** **Time: 2.45m**

Class: 2nd **Sub: EVS** **Marks: 80**

I. Answer any 5 questions. **5x6=30m**

1. How do animals help us in growing crops?
2. Write the names of two shrubs.
3. What do you mean by a temporary house?
4. What do you understand by hobbies?
5. What do you mean by big plants?
6. Who are non-vegetarians?

II. Fill in the blanks. **5x2=10m**

1. A _____ carries load for us.
2. _____ and _____ are called aquatic plants.
3. Gokul is a very _____ boy.
4. Children grow up and become _____.
5. We get wool from _____.

III. Tick (√) the correct option. **5x2=10m**

1. Which of the following is a pet?

a) Giraffe ☐ b) Dog ☐ c) Lion ☐ d) Cheetah ☐

2. Rose is called a _____

a) tree ☐ b) climber ☐ c) shrub ☐ d) herb ☐

3. Inuits lives in _____

a) igloo ☐ b) tent ☐ c) flat ☐ d) caravan ☐

4. Food gives us _____ to work and play.

a) strength ☐ b) power ☐ c) weakness ☐ d) energy ☐

5. We get butter from _____.

a) Juice ☐ b) water ☐ c) milk ☐ d) curd ☐

IV. Match the following. **5x2=10m**

1. Flat	a) A house floating on water
2. Stilt house	b) A large sprawling house with a garden
3. House boad	c) A poor man's shelter
4. Shack	d) A house in a huge building.
5. Bungalow	e) A house made on wooden poles.

V. Circle the odd one out. **$2x2^{1/2}$=5m**

1. Fruits seafood milk vegetables
2. rice sugar vegetable potato

VI. Write 'T' for true 'F' for false. **5x1=5m**

1. Trees have strong, heavy and solid stem. ☐
2. A shack is a poor man's house. ☐
3. We eat some vegetables raw. ☐
4. There are many types of hobbies. ☐
5. A big family is not called a happy family. ☐

VII.

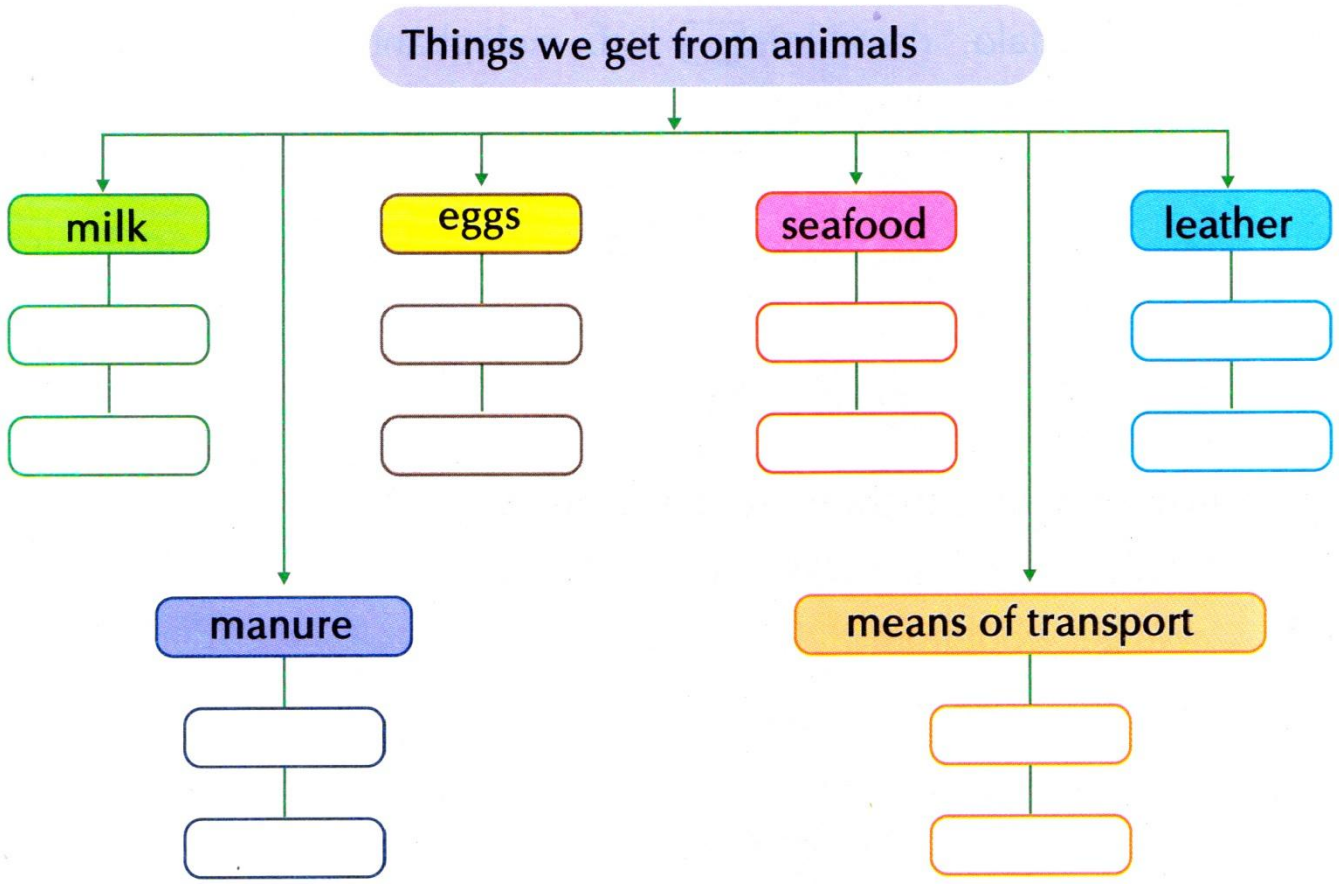

Complete the flow chart. **10m**

Y.M **Summative Assessment-I** **Time: 2.45m**

Class: 3rd **Sub: English** **Marks: 80**

I. Answer any 5 questions. **5x6=30m**

1. What were the peacocks doing?
2. Who was always hungry?
3. What did the old man ask for?
4. What promise did the tiger make to the man?
5. Why were the lanes full of water?
6. Where do the boats sail?

II. Fill in the blanks. **5x1=5m**

1. The _____ is at a standstill.
2. The crocodile moved its _____.
3. The old man was a good _____.
4. _____ sails on the rivers.
5. The cloud are _____ and making a loud noise.

III. Write the rhyming words. **5x2=10m**

1. Men _____ _____ _____
2. Fine _____ _____ _____
3. Neat _____ _____ _____
4. Wear _____ _____ _____
5. Tail _____ _____ _____

IV. Pick the odd one out. **$2x2^{1/2}$=5m**

1. Peacock frog parrot pigeon
2. Umbrella raincoat gumboot saree

V. Choose the correct word and rewrite the completed sentences.
5x2=10m

1. The farmer is very (joyful, sad) during rain.

_____

2. The mother puts on (wet, dry) clothes.

_____

3. The peacock dances (merrily, sadly)

_____

4. The children are playing with (paper boats, toys) in the flooded lane.

_____

5. The vehicle were moving (fast/slowly) in the rain.

A: _____

VI.

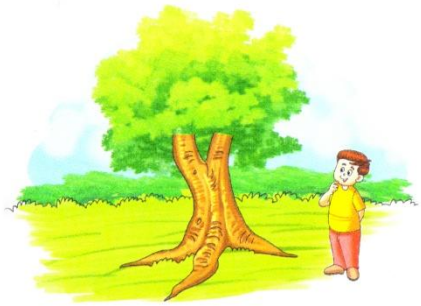

Fill in the blanks. With 'can' or 'can't'. 2x2$^{1/2}$=5m

1. Can a child climb the tall tree?
   No, a child _____, but a monkey _____ easily climb.

2.

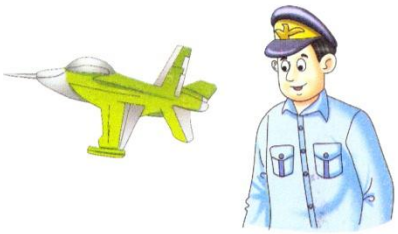

Can you fly an aeroplane?
   No, I _____ but the pilot _____.

VII. Write the plurals of the following. 5x1=5 m

1. Jackal = _____
2. Crab = _____
3. peacock = _____
4. Umbrella= _____
5. Friend = _____

VIII. Match the words opposite in meaning. 10x1=10m

1. dark	a) empty
2. full	b) boring
3. still	c) last
4. Heavy	d) slow
5. Interesting	e) dry
6. Wet	f) enemy
7. Fast	g) moving
8. Hot	h) dim
9. Friend	i) cold
10. First	j) light

Y.M **Summative Assessment-I** **Time: 2.45m**

Class: 3rd **Sub: Maths** **Marks: 80**

I. Solve the sums. **5x6=30m**

1. Rohit, Rohan and Rakesh scored equal marks in examination if their Total marks is 48, find out how many marks does each get?
2. A coat has 4 buttons. Find the number of buttons in 16 coats.
3. In a colony, there are 978 houses. Out of them 442 are vacant. How Many houses are occupied.
4. In a school, there are 1245 boys and 1032 girls. How many students Are there in that school.
5. Write the greatest number and the smallest 4-digit number.
   a) 7,0,1,9 b) 3,4,8,1
6. Round the nearest ten and hundred.
   a) 527 b) 69

II. Write the following in Hindu-Arabic and Roman numeral. 5x1=5m

1. xxx = ☐
2. 50 = ☐
3. XVI = ☐
4. 25 = ☐
5. 45= ☐

III. Write the increasing /decreasing order. **5x2=10m**

1. 4258, 7458, 975, 3418
2. 5426, 846, 1254, 6258
3. 1200, 1024, 4865, 1645
4. 210, 412, 6564, 5214
5. 5420, 2317, 1746, 6418

IV. Write the expanded from the following. **5x2=10m**

1. 4325 = _____
2. 5374 = _____
3. 4268 = _____
4. 7824 = _____
5. 2485 = _____

V. Use the place value to solve the following. **5x2=10m**

1. 82-38
2. 69-29

b) Solve the following.

3. 3684-1241+3542
4. 5 hundreds+13 ones -4 hundreds and 2 tens.
5. 215+685-453

VI. Divide. **5x2=10m**

1. 35÷5
2. 6 ÷48
3. 18÷3
4. 12÷4
5. 40÷8

VII. Write the tables of 4th & 6th. **$2x2^{1/2}$=5m**

Y.M **Summative Assessment-I** **Time: 2.45m**

Class: 3rd **Sub: Science** **Marks: 80**

I. Answer any 5 questions. **5x6=30m**

1. Why do birds build nests?
2. Why is skeletal system necessary for a living body?
3. What are the features that help a bird to fly?
4. How can we keep ourselves germ free?
5. What is germination?
6. How can we keep our house neat and clean?

II. Fill in the blanks. **5x1=5m**

1. A birds flies with _____ and _____ movements of the wings.
2. The _____ protects our brain.
3. _____ are killed by the sunlight.
4. All living things need _____ to grow.
5. The _____ bird guards the nest.

III. **Tick (√) the correct answer.** **5x2=10m**

1. _____is found in colder regions.

a) Kutcha house ☐ b) Igloo ☐

2. Birds have _____ feet with four toes on each.

a) Three ☐ b) two ☐

3. There are main _____ systems in our body.

a) eight ☐ b) twenty ☐

4. Be one your _____ while driving.

a) Left ☐ b) right ☐

5. _____ gave birth to a new plant.

a) Seeds ☐ b) Buds ☐

IV. Give two examples. **5x2=10m**

1. Flesh – eating birds _____, _____
2. Type of houses _____, _____
3. Natural things _____, _____
4. Edible seeds _____, _____
5. Movement of things _____, _____

V. Write one word answer. **3x1=3m**

1. Types of clothes worn in summer _____
2. A passage under the road _____
3. A sensitive plant _____

VI. Match the following. **4x1=4 m**

1. Junk food	a) fruit
2. Spinach	b) unhealthy
3. Duck	c) Tongue
4. Taste buds	d) webbed feet

VII. Complete the table. **10x1=10m**

Types of Beaks

VIII.

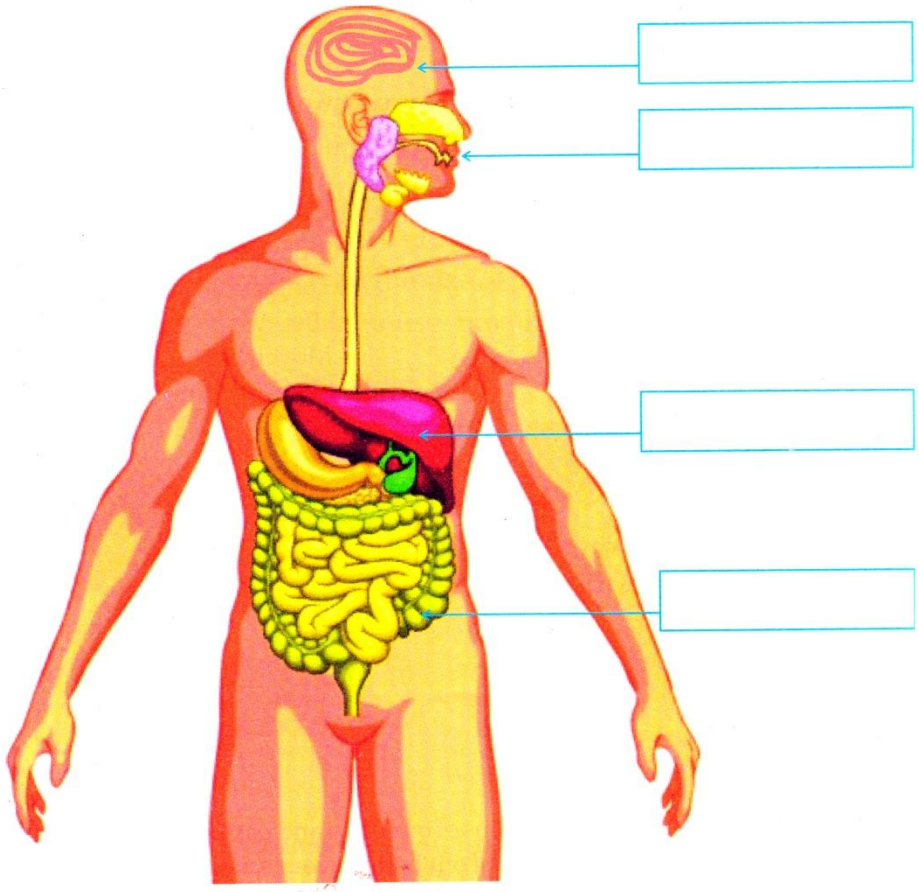

Write the names of Digestive system. **4x2=8m**

Y.M **Summative Assessment-I** **Time: 2.45m**

Class: 3rd **Sub: Social** **Marks: 80**

I. Answer any 5 questions. **5x6=30m**

1. Who live and work in the state capital?
2. Where do the northern plains of India lie?
3. Name the crops grown in our country?
4. What is pisciculture?
5. Name the four main directions.
6. Why is India divided into states and Territories?

II. Fill in the blanks. **5x2=10m**

1. _____ is called the 'ship of the desert.'
2. India is the _____ largest country in the world.
3. The main food grains are wheat, _____, _____ and maize.
4. People worship _____ and _____ during pongal festival.
5. The satpura and _____ ranges are found in the central India.

III. **Tick (√) the correct answer.** **5x1=5m**

1. _____ runs the state.

a) The chief minister ☐ b) The Governor ☐ c) The prime minster ☐
d) The president ☐

2. Himalayas means the home of _____.

a) Forest ☐ b) snow ☐ c) desert ☐ d) water ☐

3. A book of maps is called a _____.

a) Outlook ☐ b) atlas ☐ c) globe ☐ d) calendar ☐

4. _____ make our food tasty.

a) Oil ☐ b) Gravy ☐ c) spices ☐ d) None ☐

5. The Nilgiri Hills are located in _____ India.

a) South ☐ b) North ☐ c) West ☐ d) East ☐

IV. Write 'T' for true 'F' for false. **5x1=5m**

1. Population is heavy in plains. ☐
2. Aizawl is the capital of Mizoram. ☐
3. Grapes grow in winter. ☐
4. The work we do to earn money is called 'occupation.' ☐
5. India's land is same at all places. ☐

V. Match the following. **5x1=5 m**

1. Largest country	a) Chief minster
2. Union Government	b) Capital of Maharashtra
3. Delhi	c) Central Government
4. Mumbai	d) Capital of India
5. State Government	e) China

VI. Write the meanings of the following. **5x2=10m**

1. Solar system =
2. Occupation =
3. Transportation =
4. Healthy =
5. Himalayas =

VI. Write the names of States of Capitals. **5x2=10m**

1. Rajasthan –
2. Telangana _
3. Goa _
4. Manipur _
5. West Bengal _

VIII.

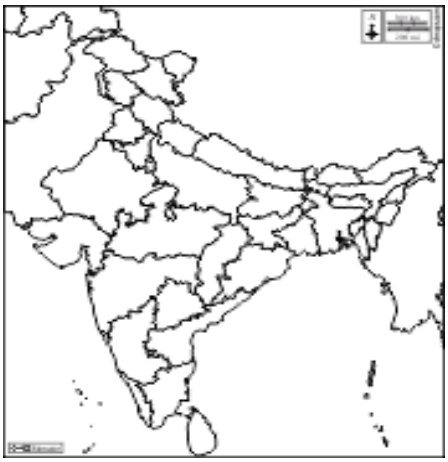

Look at the map Write the names of given below. 5x1=5m

Bihar, Kerala, Tamilnadu, Uttar Pradesh, Assam and Telangana

Y.M **Summative Assessment-I** **Time: 2.45m**

Class: 4th **Sub: English** **Marks: 80**

I. Answer any five questions. **5x6=30m**

1. What did the crocodile want?
2. Who became the successor of the king?
3. Where do the little birds soar?
4. Why did Rohit's mother scold the grandmother?
5. Who gives rest to the trees?
6. What did the crocodile want?

II. Fill in the blanks. **5x2=10m**

1. The monkey _____ up to the tree.
2. Never do these gentle _____ wrong.
3. He was the _____ man on the earth.
4. There lived a _____ king.
5. The crocodile wanted to _____ his friend.

III. **Tick (√) the correct answer.** **5x1=5m**

1. Who was greedy?

a) Monkey ☐ b) Crocodile ☐ c) Both ☐

2. The sparrow comes for:

a) Water ☐ b) grains ☐ c) crumbs ☐

3. How many sons did the king have?

a) Four ☐ b) five ☐ c) six ☐

4. Who was monkey's friend?

a) Tree ☐ b) crocodile ☐ c) snake ☐

5. Midas had heaps of _____.

a) Silver ☐ b) gold ☐ c) diamond ☐

III. Write the three forms of the verbs. **5x2=10m**

I	II	III
1. Go	_____	_____
2. Weep	_____	_____
3. Do	_____	_____
4. Have	_____	_____
5. Drink	_____	_____

IV. Circle the odd one out. **5x1=5m**

1. Heart table lungs brain
2. Hand some pretty beautiful ugly
3. King poor queen prince
4. Apple mango grapes potatoes
5. Monkey squirrel fish sparrow

V. Match the words with similar meaning. **5x1=5 m**

1. Beautiful a) difficult
2. Luscious b) big plants
3. Harsh c) nice
4. Answer d) ripe
5. Trees e) reply

VI. Use the following sentences 'and' 'as soon as.' 5x2=10m

1. Ducks swim in the river. Fish also swim in the river.

_____

2. The principal came into the class. All become silent.

_____

3. She is good dancer. She is a good singer too.

_____

4. They made a solar cooker. They also made a windmill.

_____

5. The crocodile invited him. He jumped down from the tree.

_____

VII. Unscramble these letters to write correct spelling. 5x1=5m

1. rrsspuie _____
2. uckly _____
3. autifubel _____
4. recipsou _____
5. rodcoliec _____

Y.M **Summative Assessment-I** **Time: 2.45m**

Class: 4th **Sub: Maths** **Marks: 80**

I. Word problems. **6x5=30m**

1. Which of the following numbers are divisible by 2?

a) 64285 b) 23104 c) 36708

2. Find the difference between 296759 and 542492.

3. There are 425 toys in a packet. How many toys are there in 124 packets?

4. Greatest 4-digit number using digits 7,2 and 5, repeating 5 two times.

5. Subtract 95876 from the sum of 213467 and 123788.

6. Find the common factors in each of the following.

a) 25,30 b) 12,16

II. Round these numbers to nearest 10 &1000. **5x2=10m**

a) 349 b) 4,725 c) 9,293 d) 37 e) 82

III. Arrange the following in ascending/ descending order. 5x2=10m

1. $\frac{16}{24}, \frac{14}{24}, \frac{2}{24}, \frac{11}{24}, \frac{7}{24}$

2. $\frac{10}{11}, \frac{6}{11}, \frac{8}{11}, \frac{7}{11}, \frac{9}{11}$

3. $\frac{3}{8}, \frac{7}{8}, \frac{2}{8}, \frac{5}{8}, \frac{4}{8}$

4. $\frac{7}{9}, \frac{8}{9}, \frac{3}{9}, \frac{9}{9}, \frac{5}{9}$

5. $\frac{1}{16}, \frac{9}{16}, \frac{5}{16}, \frac{11}{16}, \frac{13}{16}$

IV. Find the fraction each of the following. **$2x2^{1/2}$=5m**

1. $\frac{1}{5}$ of a kg in grams.

2. $\frac{3}{4}$ of a dozen.

V. Fill in the blanks. **5x1=5m**

1. The greatest 6-digit number formed by 2,0,6,1,8,2 _____.
2. _____+279= 279+642
3. 7 and 8 write two common multiples _____, _____.
4. Which is smaller $\frac{9}{51}$ or $\frac{13}{51}$?_____
5. 0+ _____ = 192924.

VI. Find the product. **5x2=10m**

1. 35x5000
2. 42x2000
3. 1292x28
4. 2446x137
5. 98456x65

VII. Write the next three equivalents fractions. **$2x2^{1/2}$=5m**

1. $\frac{2}{3}$, $\frac{4}{6}$, $\frac{6}{9}$ _____, _____, _____
2. $\frac{9}{15}$, $\frac{18}{30}$, $\frac{27}{45}$ _____, _____, _____

VIII. Write the Expanded from the following. **$2x2^{1/2}$=5m**

a) 8,39,405

b) 92,427

Y.M **Summative Assessment-I** **Time: 2.45m**
Class: 4th **Sub: Science** **Marks: 80**

I. Answer any five questions. **5x6=30m**

1. Explain the structure of a tooth?
2. Why do we cook food?
3. Write some features of aerial animals that help them to fly.
4. Explain the differences between the life cycle of butterfly and frog.
5. What are the uses of the food made by plants?
6. Write some tips of good digestion.

II. Tick (√) the correct answer. **5x1=5m**

1. A _____ is a specialist for teeth.
a) Chemist ☐ b) dentist ☐
2. Human being are _____
a) Carnivores ☐ b) omnivores ☐
3. Snakes, turtles lay eggs in _____
a) Holes ☐ b) nest ☐
4. ____ are well –developed in flesh-eating animals.
a) Incisors ☐ b) canines ☐
5. _____ makes the food soft and easy to biggest.
a) Cutting ☐ b) cooking ☐ c) spoiling ☐

III. Write two examples of each following. **$2x2^{1/2}$=5m**

1. Aquatic plants _____, _____
2. Gases present in the our air _____, _____

IV. Circle the wrong in these sentences and write the correct one. **$2x2^{1/2}$=5m**

1. Green plants do not prepare their own food.
_____
2. Conifers are tall and have cylindrical shape.
_____

V. Fill in the blanks. **5x1=5m**

1. Crab _____ animal.
2. There are _____ molars in each jaw.
3. Non-green plants do not have _____
4. _____ is the process of producing young ones.
5. Saliva in the mouth helps in _____ of food.

VI. Match the following. **5x2=10 m**

1. Chlorophyll	a) Green friends
2. Sugar cane	b) Green pigment
3. Veins	c) fleshy stem
4. Plants	d) from of food made by plants.
5. Glucose	e) Carry water and minerals to the leaf

VII.

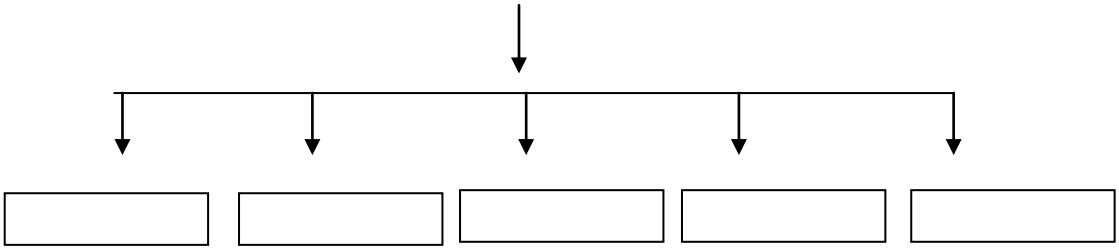

Complete it. **5x2=10 m**

Animals on the basis of their **habitats.**

VIII.

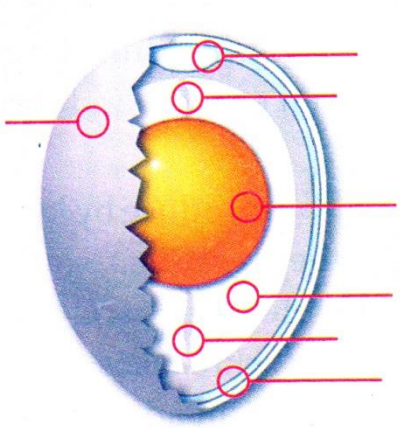

Write the names of structure of eggs. **10m**

Y.M **Summative Assessment-I** **Time: 2.45m**

Class: 4th **Sub: Social** **Marks: 80**

I. Answer any 5 questions. **5x6=30m**

1. Write any three differences between weather and climate.
2. Write a few lines about evergreen forests.
3. What is hydro- electricity?
4. Name the city, which is the capital of two states.
5. Write the name of tributaries of River Ganga.
6. How many seasons are there in our country?
7. What is CNG? What are its uses?

II. Fill in the blanks. **5x2=10m**

1. Monsoon winds carry a lot of _____.
2. The Himalayas peaks give rise to many _____.
3. Petroleum is formed from the remains of _____.
4. Desert soil is _____ fertile.
5. India divided into _____ states.

III. **Tick (√) the correct answer.** **5x1=5m**

1. Which state receives maximum rainfall in winter?

a) Punjab ☐ b) Delhi ☐ c) Tamil Nadu ☐ d) Gujarat ☐

2. Gir National park is located in _____

a) Rajasthan ☐ b) Assam ☐ c) Gujarat ☐ d) Kerala ☐

3. Plants grow in the _____.

a) Uppermost layer ☐ b) clay ☐ c) top layer ☐

4. Which is the smallest state of India?

a) Goa ☐ b) Rajasthan c) Delhi ☐ d) Manipur ☐

5. Which forest are also called tropical rainforest?

a) Tidal ☐ b) Deciduous ☐ c) Mountain ☐ d) Evergreen ☐

IV. Write 'T' for true 'F' for false. **5x1=5m**

1. In Delhi people speak only English. ☐
2. Wheat is a Rabi crop. ☐
3. Forests help in controlling soil erosion. ☐
4. Large –scale industries require highly skilled labours. ☐
5. Many wild animals have become extinct. ☐

V. Match the following. **5x1=5m**

1. Copper a) precious metal
2. Khetri b) Coal, petroleum, natural gas
3. Gold c) pollution –free fuel
4. Fossil fuels d) Copper fields
5. CNG e) Malachite

VI. Write the meanings. **5x2=10m**

1. Climate=
2. Forest=
3. Project=
4. Deserts=
5. CNG=

VII. Write the states of the capital. **5x1=5m**

State	Capital
1. Uttarakhand	
2. Meghalaya	
3. Punjab	
4. Chhattisgarh	
5. Odisha	

VIII.

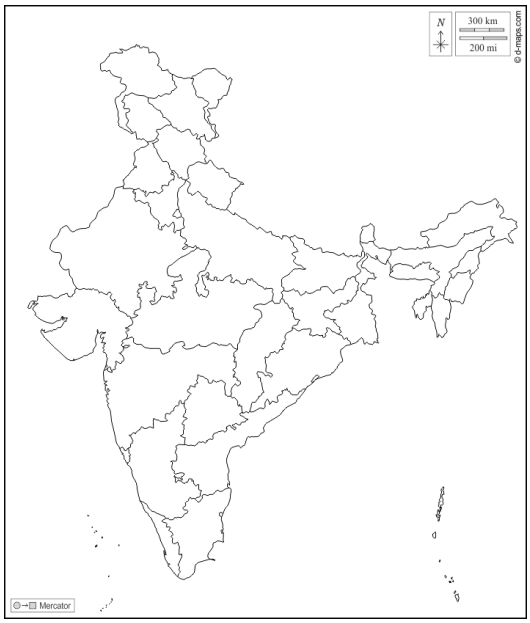

Write rivers located in map of India. **5x1=5m**

Krishna, Satluj, Ganga, Bhagirathi, Mahanadi

Y.M **Summative Assessment-I** **Time: 2.45m**

Class: 5th **Sub: English** **Marks: 80**

I. Answer any five questions. **5x6=30m**

1. Who made friends with each other?
2. Did the lion kill the dog?
3. What did the king order his minsters?
4. Why is the mother special?
5. What did the farmer do?
6. How is scorpion saved?

II. Fill in the blanks. **5x2=10m**

1. One night the donkey met a _____.
2. He gave us _____ to see them.
3. He ran out to give the happy _____ to the king.
4. The donkey was ashamed at his great _____.
5. The _____ is far away from us.

III. Tick (√) the correct answer. **5x1=5m**

1. Who got a good beating?

a) Jackal ☐ b) Fragile ☐ c) both ☐

2. Mother never stops _____.

a) Loving ☐ b) scolding ☐ c) slapping ☐

3. The princess was _____ years old.

a) ten ☐ b) eight ☐ c) twenty ☐

4. People did not want to become _____.

a) King ☐ b) ministers ☐ c) slaves ☐

5. The _____ sang a song.

a) Jackal ☐ b) donkey ☐ c) both ☐

IV. Change the following sentences into questions. **5x2=10m**

1. He gave us eyes to see.

_____

2. The other jackals bowed before him.

_____

3. He howled back at them to shut up.

_____

4. The good God made them all.

_____

5. He got the best of food.

_____

V. Write the following sentences negative & interrogative. $2x2^{1/2}$=5m

1. The doctor killed the patient.

_____

_____

2. India team won the match.

_____

_____

VI. Write the opposite of the following words. 5x1=5 m

1. Happy _____
2. Possible _____
3. Sure _____
4. Appear _____
5. Longer _____

VI. Using 'used to' rewrite the following sentences. 5x2=10m

1. The former worked on the farm.

_____

2. The donkey had to work hard.

_____

3. The donkey brayed very loudly.

_____

4. They washerman washed the clothes.

_____

5. He returned to the washerman on time.

_____

VII. Find the two smaller words in each of the following words. $2x2^{1/2}$=5m

Calendar

Frighten

Y.M **Summative Assessment-I** **Time: 2.45m**

Class: 5th **Sub: Maths** **Marks: 80**

I. Word problems. **6x5=30m**

1. Draw lines AB, CD, and EF so that they are concurrent at a point O.
2. A bean plant measured 8.6 cm on Friday. It grew another 1.25 cm On Saturday. What was its height on Saturday.
3. Mona can swim 100 m in 42.1 seconds. Akshay can swim the same Distance in 42.05 seconds. Who is faster?
4. LCM and HCF of two numbers are 54 and 9, respectively. If one of the Numbers is 18, find the other number.
5. Find the complementary &Supplementary angles.

a) 130^0 b) 55^0

6. Round of the following numbers to the lakhs & ten Lakhs.

a) 142536 b) 4535105

II. Name the following angles. **4x3=12**

Figure	Name of Angle	Vertex	Arms of Angle
a) 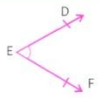			
b) 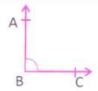			
c) 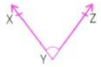			
d) 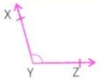			

III. Addition and Subtraction the following. **4x2=8m**

1. $2\frac{1}{2} + 2\frac{1}{4}$

2. $9 - \frac{3}{4}$

3. $\frac{1}{12} + \frac{3}{4}$

4. $3\frac{2}{3} - 1\frac{1}{4}$

IV. Find the HCF by long Division method. **5x2=10m**

1. 900,1125,1350
2. 161,171

b) Which of the following numbers divisible by 11?

1. 23,45,678 2) 3,663 3) 28,35,155

V. Write the following in expanded from. **$2x2^{1/2}$=5m**

1. 192.295
2. 1335.67

VI.

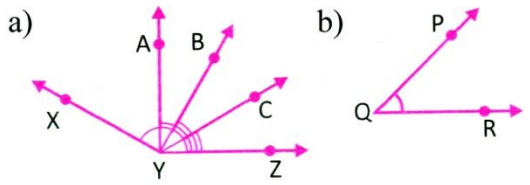

Use a protractor and measure the following angles. $2x2^{1/2}$=5m

VII. Definitions. **$2x2^{1/2}$=5m**

1. Mixed fraction:
2. Adjacent angles:

VIII. Write the following numbers in the International place value chart. **$2x2^{1/2}$=5m**

1. 36481293

2. 783693607

Y.M **Summative Assessment-I** **Time: 2.45m**

Class: 5th **Sub: Science** **Marks: 80**

I. Answer any five questions. **5x6=30m**

1. Name the five main components of food with their examples.
2. How are animals helpful in dispersal of seeds?
3. What does a habitat provide to an animal?
4. What are the different parts of nervous system with their functions?
5. Why do plants scatter their seeds?
6. Mention four ways by which germs can spread.

II. Fill in the blanks. **5x1=5m**

1. Fast provide _____ to the body.
2. _____ is the framework of bones.
3. ____ can changes from one state to another.
4. Never use _____ appliances with wet hands.
5. Wounds should be cleaned with an _____ lotion.

III. **Tick (√) the correct answer.** **5x1=5m**

1. Eggs are rich in _____.

a) Carbohydrates ☐ b) proteins ☐

2. In a sprain, the injured area _____ up.

a) swells ☐ b) burns ☐

3. _____ provides energy to the body.

a) Burger ☐ b) Fruits ☐

4. _____ have fixed shape and volume.

a) Liquids ☐ b) Solids ☐

5. Insects breathe through _____.

a) Spiracles ☐ b) lungs ☐

IV**. Write two examples of each following.** **5x2=10m**

1. Communicable diseases _____, _____
2. Animals having spiracle _____, _____
3. Plants grow from stem _____, _____
4. Reasons behind burning _____, _____
5. Energy-giving nutrients _____, _____

V. Write the meanings of the following. **5x1=5 m**

1. Skeleton –
2. First aid-
3. Habitat –
4. Solution-
5. Seedling –

VI.

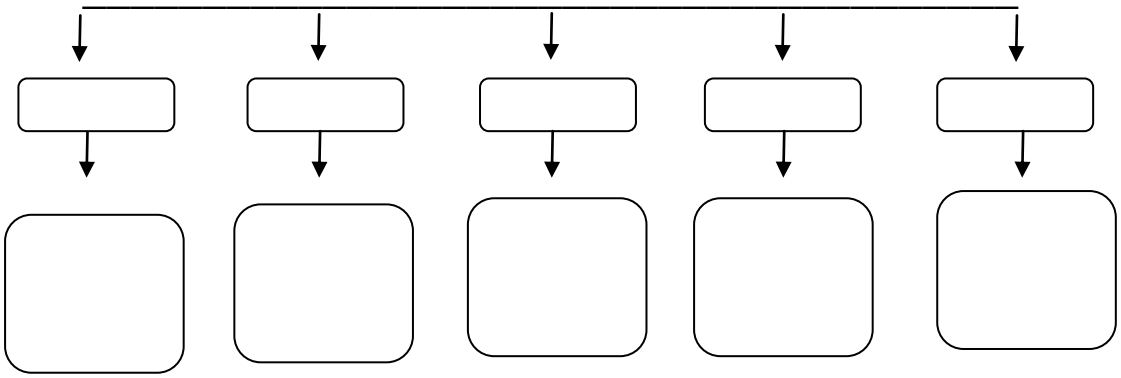

Complete the table. **10x1=10m**

Features of habitats

VII. Match the following. **5x1=5 m**

1. Soft bones	a) Fungus
2. Ringworms	b) Fit and healthy
3. Common cold	c) Calcium
4. Sunlight	d) Virus
5. Balanced	e) Disinfectant.

VIII.

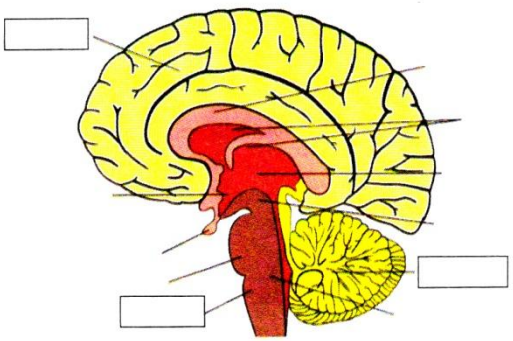

Name the parts of Brain. **10m**

Y.M **Summative Assessment-I** **Time: 2.45m**

Class: 5th **Sub: Social** **Marks: 80**

I. Answer any five questions. **5x6=30m**

1. Which is the busiest airport in India?
2. Explain various methods of waste disposals.
3. Name two means of personal communication.
4. What is the shape of the Earth at the top and at the bottom?
5. Map are more useful than globes. Give reason.
6. How has the life of the people changed in modern times?

II. Fill in the blanks. **5x2=10m**

1. The _____ in Germany are called 'utobans.'
2. Directions are always measured from _____.
3. The two points on the globe are called its _____.
4. It is connected by air to many _____ cities.
5. _____ was the turning point in the means of transport.

III. **Tick (√) the correct answer.** **5x1=5m**

1. _____ is the cheapest mode of transport.

a) Waterways ☐ b) Airways ☐ c) Railways ☐

2. A map has _____ components.

a) 3 ☐ b) 6 ☐ c) 4 ☐

3. We can _____ some waste materials.

a) Reduce ☐ b) reuse ☐ c) recycle ☐

4. The prairies are very vast, flat and treeless regions of _____.

a) Snow ☐ b) grounds ☐ c) grasses ☐

5. The first newspaper was printed in _____.

a) 1605 ☐ b) 1615 ☐ c) 1595 ☐

IV. Write 'T' for true 'F' for false. **5x1=5m**

1. Environment refers to our neighbourhood. ☐
2. Radio was invented by Marconi. ☐
3. Modern machines are used in the farming prairies. ☐
4. The shortest latitude is the Equator. ☐
5. A map is drawn on a flat surface. ☐

V. Write the meanings of the following. 5x2=10 m

1. Golden Quadrilateral=
2. Communication =
3. Globe=
4. Scale =
5. Oasis =

VI. Draw the signs and symbols of the following. 5x2=10m

Places	Signs/symbols
1. Dam 2. Tree 3. State boundary 4. Stream 5. Bridge	

VII. Match the following. 5x1=5m

1. Vegetable	a) Air pollution
2. Plastic	b) Compost
3. Burning	c) Non- biodegradable
4. Manure	d) Biodegradable

VIII.

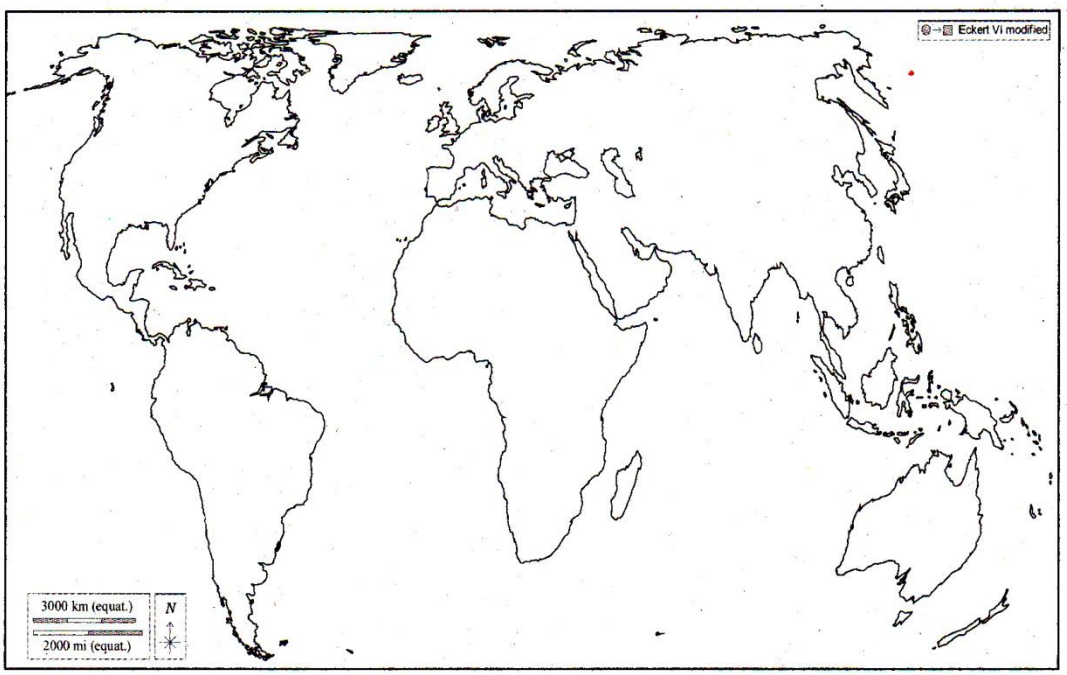

Write any five oceans located in the world map. 5x1=5 m