Y.M **Formative Assessment-III** **Time: 45min**

Class- 1st **Sub: English** **Marks: 20**

Name: **Roll no:**

I. Answer the following questions: **3x2=6m**

1. Was monkey a good judge?

A: _____

2. Where should the children play?

A: _____

3. What were the various types of homes?

A: _____

II. Fill in the blanks: **4x1=4m**

1. The monkey took the cake and made _____.
2. There is _____ grass everywhere.
3. Flower _____ petals. (has/ have)
4. Two cats found a large piece of _____.

III. Complete the spellings: **4x1=4m**

1. h ___ m ____
2. ____ ig
3. h ___ ___ s ___ s
4. sp ___ c ___ ___ l

IV. Look at the given picture and complete the sentences: 2x2=4m

2.

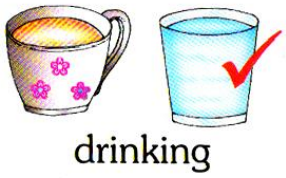

Akhtar _____

_____

3.

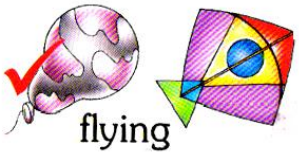

Manisha _____

_____

V. Match these opposite words: **4x1/2=2m**

Tall	many
Big	short
One	white
Black	small

Y.M **Formative Assessment-III** **Time: 45min**

Class- 1st **Sub: Maths** **Marks: 20**

Name: **Roll no:**

I. Word problems: **3x2=6m**

1. Meena has 5 kites. She bought 4 more. How many kites are there in all?
2. A man saves Rs. 541 in one month. How much money will he save in 5 months?
3. There are 13 bananas. 5 bananas were eaten by a monkey. How many bananas were left?

II. Count on the abacus and fill in the blanks: **2x2=4m**

Tens Ones

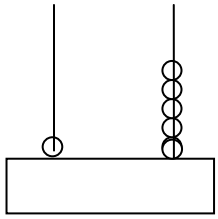

___ + ___ = ☐

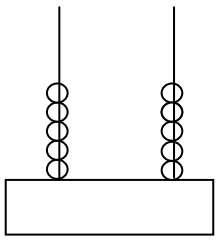

____ + ____ = ☐

III. Subtract the following by crossing lines: **2x2=4m**

1. 7- 4 = ☐

2. 6-4= ☐

IV.

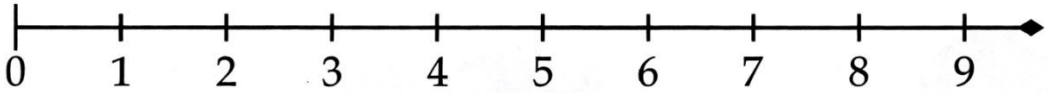

Subtract the following on number line: **1x2=2m**

8 – 3 = ☐

V. Multiply of the following: **2x2=4m**

2 8 6 4 0 7

X 8 x 4

☐ ☐

Y.M **Formative Assessment-III** **Time: 45min**

Class- 1st **Sub: EVS** **Marks: 20**

Name: **Roll No:**

I. Answer the following questions: **3x2=6m**

1. Where does the principal sit?

A: _____

2. Which animal is the fastest animal?

A: _____

3. Who makes wooden furnitures?

A: _____

II. Tick (√) the correct answer: **4x1=4m**

1. Who guards our houses?

a) Electrician ☐ b) watchman ☐ c) Tailor ☐ d) Carpenter ☐

2. A cow lives in a _____.

a) burrow ☐ b) hole ☐ c) stable ☐ d) shed ☐

3. Our teachers sit in their free periods in the _____ room.

a) Staff ☐ b) music ☐ c) canteen ☐ d) dance ☐

4. A lion lives in a _____.

a) Den ☐ b) kennel ☐ c) stable ☐ d) shed ☐

III. Fill in the blanks: **4x1=4m**

1. We learn to read and _____ in school.
2. A rabbit lives in a _____.
3. A _____ looks after our garden.
4. A _____ stitches our clothes.

IV.

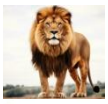

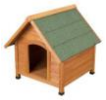

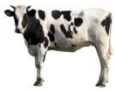

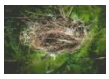

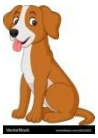

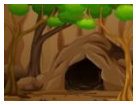

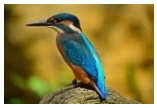

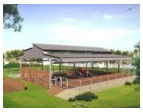

Match the pictures animals with their homes. **4x1=4m**

V. Write 'T' for true 'F' for false. **2x1=2m**

1. A housemaid helps us to keep our home clean. ☐
2. A doctor and a nurse help us when we are sick. ☐

Y.M **Formative Assessment-III** **Time: 45min**

Class- 2nd **Sub: English** **Marks: 20**

Name: **Roll no:**

I. Answer the following questions: **3x2=6m**

1. Name any two yellow objects.

A: _____

2. What type of person was the rich man?

A: _____

3. Which clothes did Mrs. Singh buy?

A: _____

II. Fill in the blanks: **4x1=4m**

1. A swan is _____.
2. The greedy rich man gave him some _____ containers.
3. Rahul bought a _____.
4. The poor man borrowed a tin _____.

III. Tick (√) the correct answer: **4x1=4m**

1. What is red?

a) Poppy ☐ b) Barley ☐ c) clouds ☐

2. Moral of the lesson.

a) Greed is an evil ☐ b) Greed is good ☐ c) Both ☐

3. What did not the children eat?

a) Cold drink ☐ b) Chowmein ☐ c) Ice cream ☐

4. The rich man went to the _____.

a) police ☐ b) Greed is good ☐ c) Both ☐

IV. Write the homonyms of the words: **4x1=4m**

1. die _____
2. Know _____
3. story _____
4. right _____

V. Circle the odd sound in each group: **2x1=2m**

1. how low now bow

2. man fan can son

Y.M **Formative Assessment-III** **Time: 45min**

Class- 2nd **Sub: Maths** **Marks: 20**

Name : **Roll no:**

I. Word problems: **3x2=6m**

1. Draw the any four solid shapes.
2. Complete the following number patterns.

a) 63,65,67,69 _____, _____, _____, _____

b) 13,26,39,52 _____, _____, _____, _____

3.

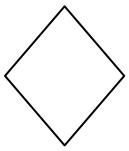

Number of sides = _____

Number of vertices= _____

II. Write the number –name for each fraction: **4x1=4m**

a) $\frac{3}{4}$ _____

b) $\frac{7}{10}$ _____

c) $\frac{4}{8}$ _____

d) $\frac{6}{9}$ _____

III. Fill in the blanks: **4x1=4m**

1. A circle has _____ slant lines.
2. 11 as numerator and 8 as denominator _____
3. Z Y X W next continue pattern _____
4. A rectangle has _____ horizontal lines and _____ vertical lines.

IV.

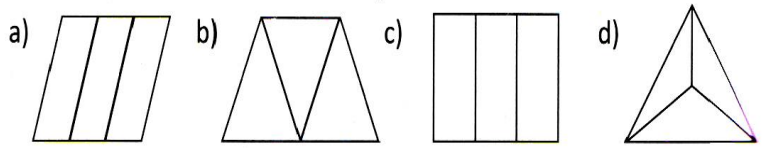

Colour two-third ($\frac{2}{3}$) of each shape: **4x1=4m**

V. Name the following: **2x1=2m**

1. Two spherical objects _____ _____
2. Two conical objects _____ _____

Y.M **Formative Assessment-III** **Time: 45min**

Class- 2nd **Sub: EVS** **Marks: 20**

Name : **Roll no:**

I. Answer the following questions: **3x2=6m**

1. Where do you deposit your money?

A: _____

2. Write about two good food habits?

A: _____

3. Name two safety rules you follow at home.

A: _____

II. Fill in the blanks: **4x1=4m**

1. We must always walk on the _____.
2. We must drink enough _____ to remain healthy.
3. We deposit our money in the _____.
4. We buy items of daily use from _____.

III. Tick (√) the correct answer: **4x1=4m**

1. There is a market near my _____.

a) Neighbourhood ☐ b) temple ☐ c) school ☐ d) house ☐

2. We get energy to work and play from _____.

a) Stone ☐ b) sweets ☐ c) food ☐ d) water ☐

3. Safety keeps us safe and _____.

a) Disturbed ☐ b) sound ☐ c) unsound ☐ d) all ☐

4. We buy _____ from the dairy.

a) Milk ☐ b) cold drink ☐ c) tea ☐ d) coffee ☐

IV. Write 'T' for true 'F' for false: **3x1=3m**

1. A fire station extinguishes fire. ☐
2. Water does not keep us healthy. ☐
3. We must cross the road when light is green. ☐

V. Match the road signs: **3x1=3m**

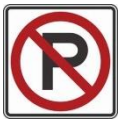

Children crossing

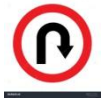

No parking

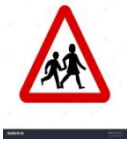

No U Turn

Y.M **Formative Assessment-III** **Time: 45min**

Class- 3rd **Sub: English** **Marks: 20**

Name: **Roll no:**

I. Answer the following questions: **3x2=6m**

1. What was the plan of the wise crane?

A: _____

2. By What should we count our days?

A: _____

3. What did he shell?

A: _____

II. Fill in the blanks: **4x1=4m**

1. A _____ snake lived in a hole under the tree.
2. He used to add a lot of _____ to his milk.
3. The _____ killed the snake.
4. Count your _____ by stars.

III. Tick (√) the correct answer: **3x1=3m**

1. Where did the coins fell?

a) In the lake ☐ b) In the pond ☐ c) In the bag ☐

2. Count your gardens by your:

a) Flowers ☐ b) leaves ☐ c) both ☐

3. Who lived in the hole?

a) Wolf ☐ b) Rabbit ☐ c) snake ☐

IV. Change the following sentences into plural: **3x1=3m**

1. A horse is an animal.

_____

2. The bird is on the tree.

_____

3. You are a teacher.

_____

V. Write the past tense of the following words: **4x1=4m**

1. grow _____
2. die _____
3. fly _____
4. do _____

Y.M **Formative Assessment-III** **Time: 45min**

Class- 3rd **Sub: Maths** **Marks: 20**

Name: **Roll no:**

I. Word problems: **3x2=6m**

1. Shilpa blew out one- third of 24 candles.How many did she blow?
2. Convert in to centimetres.

a) 3 m 25 cm b) 12m

3.

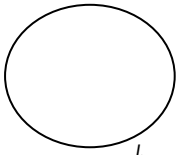

Shape _____ Edges _____

Faces _____ Corners _____

II. Tick (√) the fraction that have 6 as denominator: **4x1=4m**

a. $\frac{6}{10}$ ☐ b) $\frac{4}{6}$ ☐

ii) Solve:

a) $\frac{1}{2}$ of 48 b) $\frac{1}{3}$ of 63

III. Complete the following table: **4x1=4m**

	Shape	Number of equal parts	Number of shaded parts	Fraction
a)	1 2 3 4	4	3	$\frac{3}{4}$
b)	1 2 3 4 5 6 7			
c)	1 2 3 4			
d)	1 2 3 4 5 6 7			

IV. Convert into grams & kilograms: **2x2=4m**

1. 12000g 2. 25kg

V. Fill in the blanks with (km,m and cm/ kg or g): **4x1/2=2m**

1. a dozen bananas _____
2. Length of a pencil = 10 ☐
3. One 5 kg weight = five _____ g weights.
4. Length of a bed =2 ☐

Y.M **Formative Assessment-III** **Time: 45min**
Class-3rd **Sub: Science** **Marks: 20**
Name: **Roll no:**

I. Answer the following questions: **3x2=6m**

1. How does an elephant use its trunk?

A: _____

2. What does soil formed?

A: _____

3. Name the three main seasons. Explain them.

A: _____

II. Fill in the blanks: **4x1=4m**

1. Water exists in _____ forms.
2. Soil is a _____ resource.
3. Animals are divided into groups depending upon their _____.
4. Food gives _____ to grow and to do work.

III. Tick (√) the correct answer: **3x1=3m**

1. An _____ has trunk for eating and drinking.

a) insect b) elephant

2. Potters use _____ to make pots.

a) sand soil b) clayey soil

3. Air also contains _____.

a) germs b) terms

IV. Give two examples of each the following: **2x2=4m**

1. Omnivores _____ _____
2. Minerals found in soil _____ _____

V.

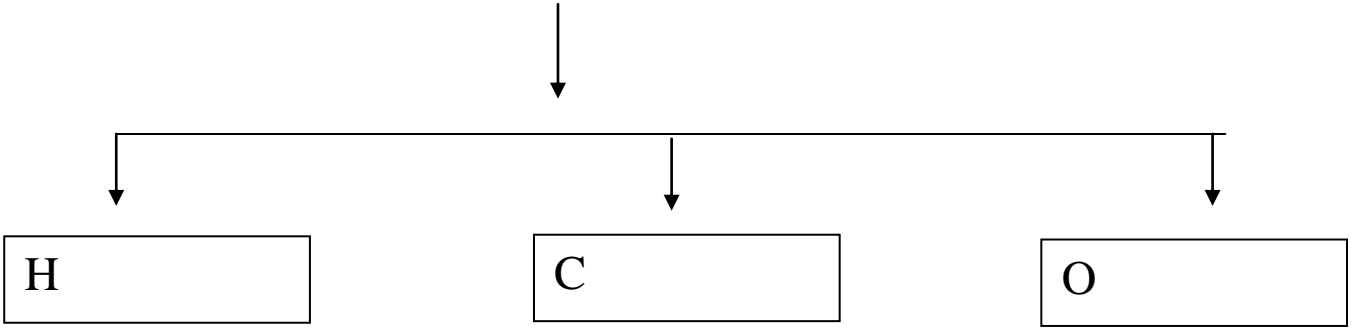

Complete the table: **3x1=3m**

Eating habits of animals

Y.M **Formative Assessment-III** **Time: 45min**
Class-3rd **Sub: Social** **Marks: 20**
Name: **Roll no:**

I. Answer the following questions: **3x2=6m**

1. Write any three functions of Gram panchayat.

A: _____

2. Why did early man move from place to place?

A: _____

3. How did early man tame animals?

A: _____

II. Fill in the blanks: **4x1=4m**

1. _____ also helps Gram panchayat in their works.
2. The early men used fire to _____ wild animals.
3. _____ and _____ were used to pull the carts.
4. India has small as well as _____ villages.

III. Tick (√) the correct answer: **4x1=4m**

1. Most of people use _____ to go to other places.

a) Car ☐ b) train ☐ c) bullock cart ☐

2. _____ was the first tamed animal by the early men.

a) Horse ☐ b) Dog ☐ c) Elephant ☐ d) Cart ☐

3. What is a flat structure for support over water called?

a) Boat ☐ b) Raft ☐ c) Sledge ☐ d) Ship ☐

4._____ houses are generally found in villages.

a) Metal ☐ b) Wooden c) Kuchcha ☐

IV. Write 'T' for true 'F' for false: **3x1=3m**

1. The life of villages are so easy. ☐
2. The early men did not like the idea of taming animals. ☐
3. Most of the people in our country live in villages. ☐

V. Write the meanings: **3x1=3m**

1. Occupation:
2. Caves:
3. Farming:

Y.M **Formative Assessment-III** **Time: 45min**

Class-4th **Sub: English** **Marks: 20**

Name: **Roll no :**

I. Answer the following questions: **3x2=6m**

1. Why did they swim across the river?

A: _____

2. Whom did he put as watchmen in the garden at last?

A: _____

3. What do children wish to say right?

A: _____

II. Fill in the blanks: **4x1=4m**

1. Give me moral , _____ and _____.
2. He had a beautiful _____ in his village.
3. On the way,they came to a _____
4. I have cold, so I can't _____ anything.

III. Tick (√) the correct answer: **3 x1=3m**

1. How many did they count?'

a) Two ☐ b) Seven ☐ c) Five ☐

2. Who got the idea to get the mangoes?

a) Blind man ☐ b) Lame man ☐ c) Merchant ☐

3. Teach me to shine like the _____.

a) Starts ☐ b)light ☐ c) height ☐

IV. Write the correct form of verbs and complete the sentences: 3m

1. Nobody _____ (care) for her.
2. They _____ (laugh) at the beggar.
3. He _____ (serve) the ball first.

V. Write 'a', 'an' or 'the' before each of the words: **4x1=4m**

1. _____ power
2. _____ eagle
3. _____ earth
4. _____ dog

Y.M **Formative Assessment-III** **Time: 45min**

Class-4th **Sub: Maths** **Marks: 20**

Name: **Roll no:**

I. Word problems: **3x2=6m**

1. Draw the shape of your Tiffin box.can you say is it a polygon or not?
2. Find the area of rectangular floor whose length is 20 m and breadth is 24 m.
3. Find the perimeter of a rectangle whose length is 4 cm and breadth is 2cm.

II.

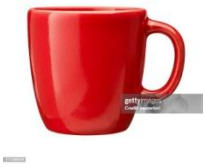

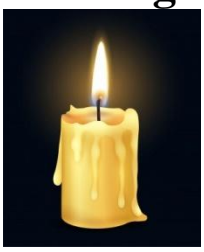

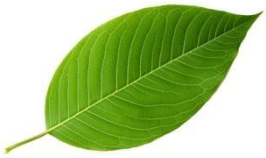

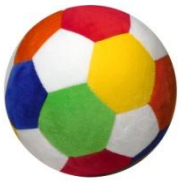

Identify the following objects as symmetrical or non-symmetrical.4m

III. Convert into L&kL **2x2=4m**

a) 2450 L

b) 8659ml

IV.

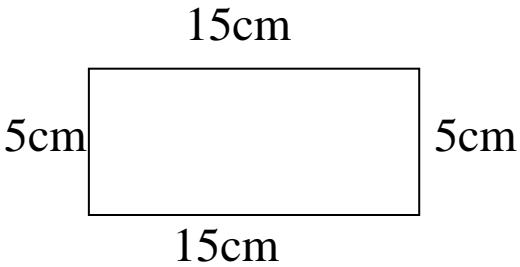

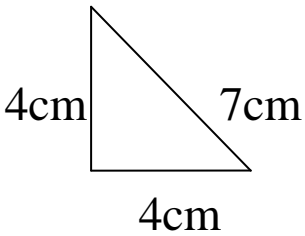

Find the perimeter of the following: **2x2=4m**

V. Write 'T' for true statement or 'F' for false one. **2x1=2m**

1. A rectangle is quadrilateral. ☐
2. A polygon is a closed curve. ☐

Y.M **Formative Assessment-III** **Time: 45min**
Class-4th **Sub: Science** **Marks: 20**
Name: **Roll no:**

I. Answer the following questions: **3x2=6m**

1. How can first-aid box help you?

A: _____

2. Name the describe three types of forces.

A: _____

3. Explain the layers of the Earth.

A: _____

II. Fill in the blanks: **3x1=3m**

1. Stars can be seen bigger and clearer with the _____ telescope.
2. The _____ force is more on a rough surface.
3. Obey the traffic _____ and traffic _____.

III. Tick (√) the correct answer: **3x1=3m**

1. Always walk _____ of the road.

a) In the middle ☐ b) on the safer side ☐

2. The sun is the ultimate source of _____.

a) Energy ☐ b) force ☐

3. Planets do not _____ like stars.

a) Shine ☐ b) move ☐

IV. Write the meanings: **4x1=4m**

1. Satellites=
2. Energy=
3. Accident=
4. Force=

V. Name of the following: **4x1=4m**

1. Stars found in clusters _____
2. The planet closest to the sun _____
3. The biggest planet _____
4. Groups of stars _____

Y.M **Formative Assessment-III** **Time: 45min**

Class-4th **Sub: Social** **Marks: 20**

Name : **Roll no:**

I. Answer the following questions: **3x2=6m**

1. What are inexhaustible resources? Give examples.

A: _____

2. How can a person serve its society?

A: _____

3. Which city is the major centre of information Technology?

A: _____

II. Fill in the blanks: **3x1=3m**

1. _____ is called the 'pink city'.
2. The most populous state in India is _____.
3. Petroleum is refined to get _____ and _____.

III. Tick (√) the correct answer: **3x1=3m**

1. Where is southern plateau located?

a) South ☐ b) West ☐ c) North ☐ d) East ☐

2. _____ is the means of transport in desert.

a) Bullock-cart ☐ b) Camel ☐ c) Cow ☐ d) Ship ☐

3. India is _____ largest country in the world.

a) Second ☐ b) seventh ☐ c) fifth ☐

IV. Write 'T' for true 'F' for false: **3x1=3m**

1. The land area covered by India is 2.4% of the world's land. ☐
2. We need air to breathe ☐
3. Desert has moderate climate. ☐

V. Write the Long answers of the following: **$2x2^{1/2}$=5m**

1. Where is the Great Indian Desert Located?

A: _____

2. Where are Southern plateaus located?

A: _____

Y.M **Formative Assessment-III** **Time: 45min**

Class-5th **Sub: English** **Marks: 20**

Name: **Roll No:**

I. Answer the following questions: **3x2=6m**

1. Who was wise?

A: _____

2. What did emperor ask Birbal to count?

A: _____

3. Where does the rain clatters?

A: _____

II. Tick (√) the correct answer: **3 x1=3m**

1. They were trapped in a _____.

a) net ☐ b) house ☐ c) cage ☐

2. Birbal was _____.

a) Wise ☐ b) witty ☐ c) both ☐

3. Like a _____ down the gutter roars!

a) river ☐ b) rain ☐ c) lake ☐

III. Change the following sentences from active to passive: 2x2=4m

1. A hunter had spread a net.

_____

2. He cut the cords of the net.

_____

IV. Write the opposites of the following words. **4x1=4m**

1. Long _____
2. Thick _____
3. Broad _____
4. Swift _____

V. Underline the verbs in the following sentences: **3x1=3m**

1. They did the same as told by their leader.
2. He cut the cords into pieces.
3. They all alighted on the ground.

Y.M **Formative Assessment-III** **Time: 45min**

Class-5th **Sub: Maths** **Marks: 20**

Name: **Roll No:**

I. Word problems: **3x2=6m**

1. How many pieces of 3m length can be cut from a 12m 66cm long cloth?
2. Multiply the following.

a) 40 g 550 mg by 15

3. Find the area of a square with each side 10m

II. Change the following into decimals: **2x2=4m**

1. 132 km 50 m

2. 3 m 37 cm

III.Divide the following: **2x2=4m**

1. 20L 450 ml ÷5

2. 1kl 481 ÷4

IV. Find the perimeter using the formula: **2x2=4m**

1. l= 6.8m, b=2 m

2. l=24 cm , b= 16 cm

V. Find the Volume: **2x1=2m**

1. l=10cm, b=15 cm, h=10 cm, V = _____ cu cm
2. 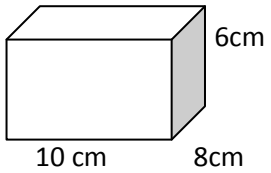

Y.M **Formative Assessment-III** **Time: 45min**

Class-5th **Sub: Science** **Marks: 20**

Name: **Roll No:**

I. Answer the following questions: **3x2=6m**

1. Explain the 'Greenhouse Effect.'

A: _____

2. List the uses of air pressure.

A: _____

3. How are artificial satellites useful to us?

A: _____

II. Fill in the blanks: **4x1=4m**

1. The sun made up of _____ and _____.
2. Nearly three-fourths of the air is _____ gas.
3. _____ clothes in rivers causes water pollution.
4. Air is made up of gases, some _____ and _____ particles.

III. Give two examples of each the following: **2x2=4m**

1. Properties of air : _____ _____
2. Sources of air pollution _____ _____

IV. Tick (√) the correct answer: **3x1=3m**

1. There are _____ main layers of atmosphere.

a) Six ☐ b) five ☐

2. _____ is an eco-friendly gas to use in vehicle.

a) CNG ☐ b) Chlorine ☐

3. Carbon dioxide _____ burning.

a) Stops ☐ b) supports ☐

V.

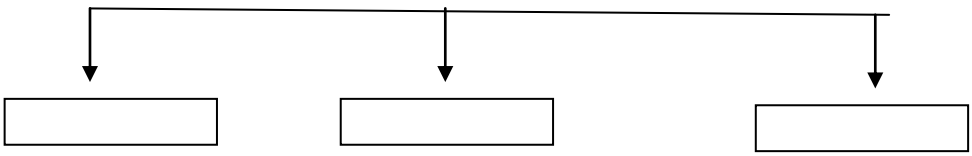

Complete the table: **3x1=3m**

Methods to purify water

Y.M **Formative Assessment-III** **Time: 45min**
Class-5th **Sub: Social** **Marks: 20**
Name: **Roll No:**

I. Short answer the following questions: 3x2=6m

1. What is 'cuneiform'?

A: _____

2. What is the proper care for polio?

A: _____

3. Name the fuel which is drilled and refined to get petrol.

A: _____

II. Fill in the blanks: 3x1=3m

1. The _____ engine was invented in 1814.
2. Vaccination and _____ assist in checking diseases.
3. _____ were the first to develop a proper order of writing.

III. Tick (√) the correct answer: 3x1=3m

1. _____ are the basis of all languages.

a) Symbols ☐ b) Scripts ☐ c) sounds ☐

2. The normal temperature of human body is _____.

a) 98.3 ^{0}F ☐ b) 98.70F ☐ c) 98.4 ^{0}F ☐

3. Which was the first fuel used in machine?

a) Coal ☐ b) Mineral oil ☐ c) Diesel ☐

IV. Write 'T' for true 'F' for false: 3x1=3m

1. Petrol is cheaper than coal. ☐
2. Our paper is made from the wood pulp. ☐
3. Hydroelectricity is a machine that generates electricity. ☐

V. Long answer the following questions: 2x2$^{1/2}$=5m

1. Name the Scripts which are very difficult.

A: _____

2. How is microscope helpful in detecting diseases?

A: _____